Finding Half and Quarter

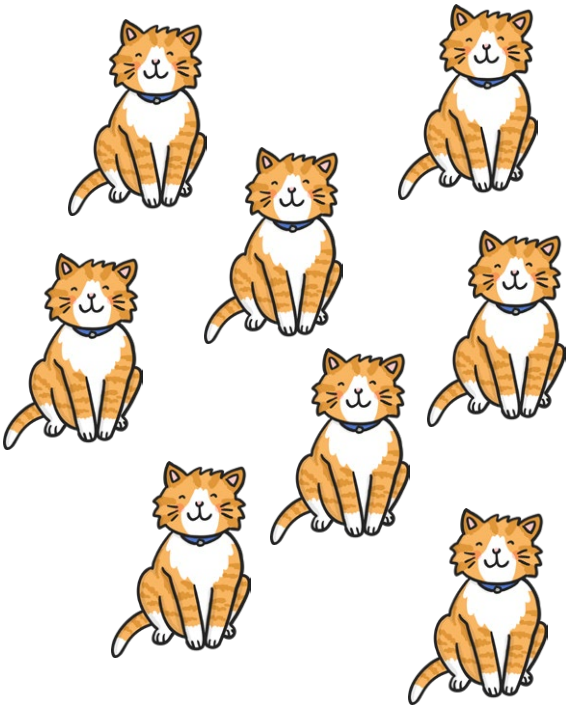

Circle $\frac{1}{4}$ of the cats.

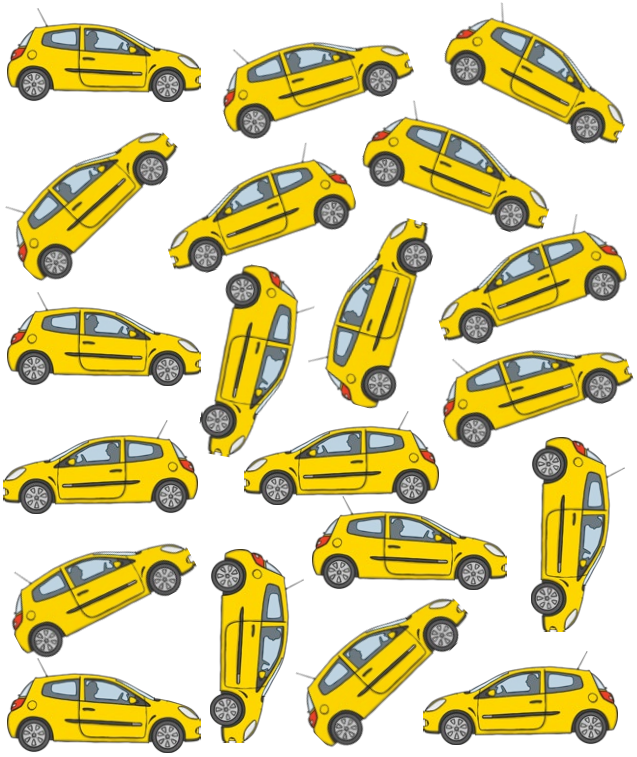

Circle $\frac{1}{4}$ of the cars.

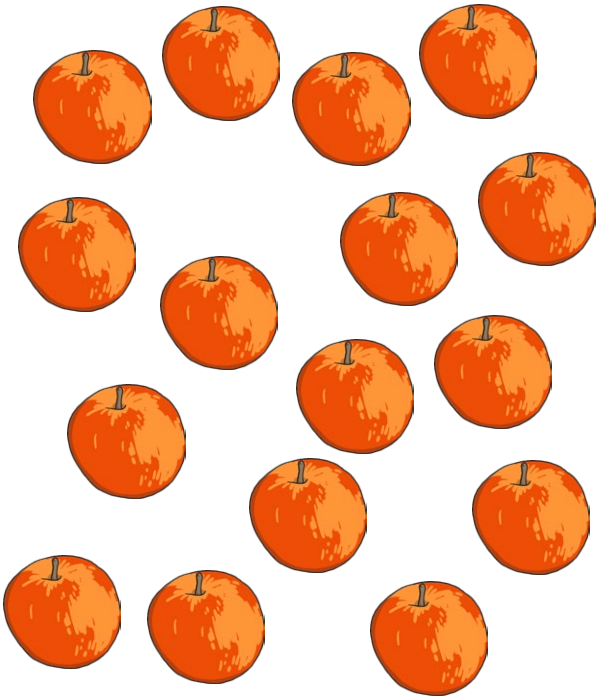

Circle $\frac{1}{4}$ of the apples.

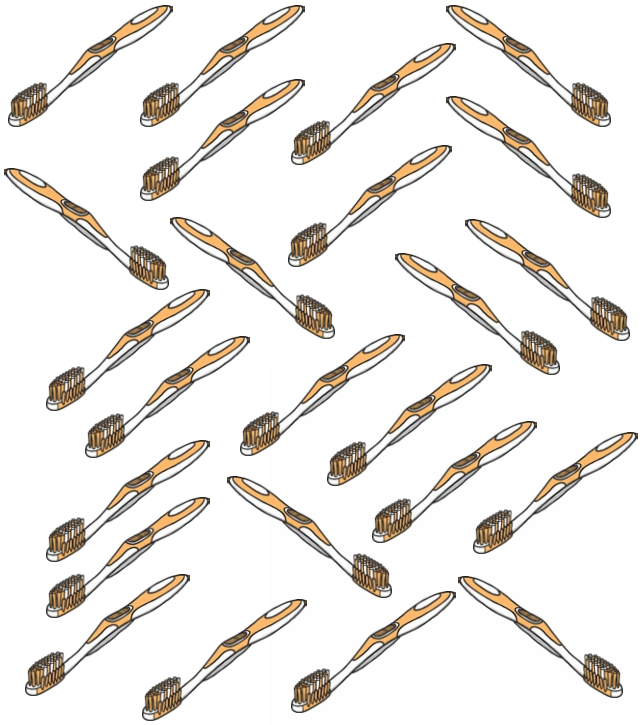

Circle $\frac{1}{4}$ of the toothbrushes.

REGENT STUDIES
Focused education on life's walk!
www.regentstudies.com

Finding Half and Quarter

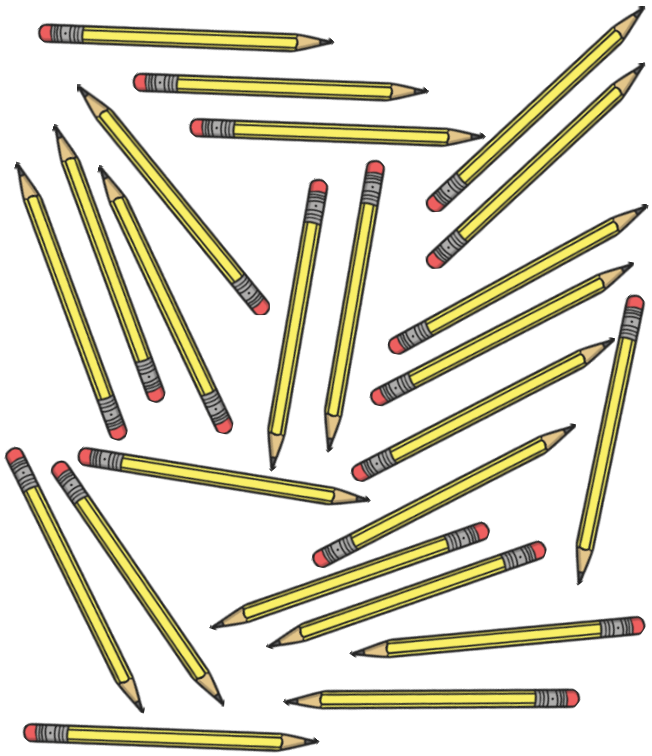

Circle $\frac{1}{4}$ of the pencils.

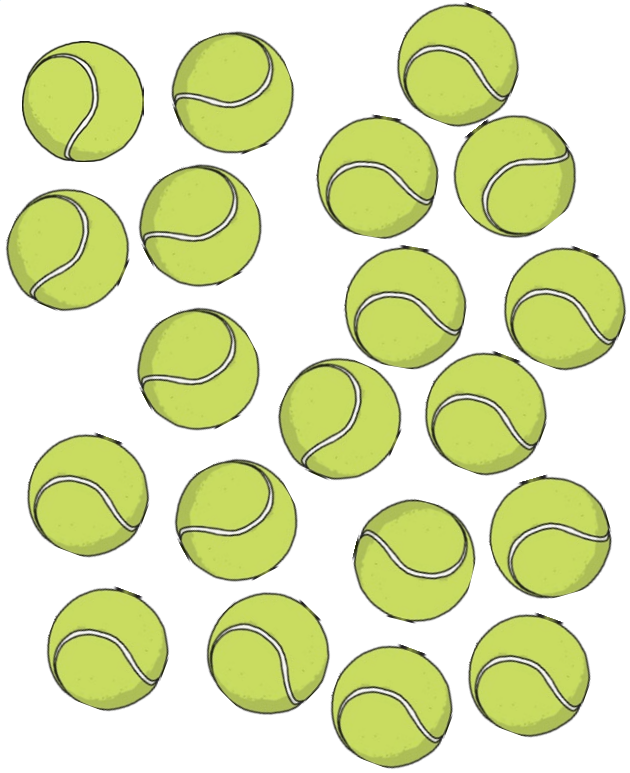

Circle $\frac{1}{2}$ of the tennis balls.

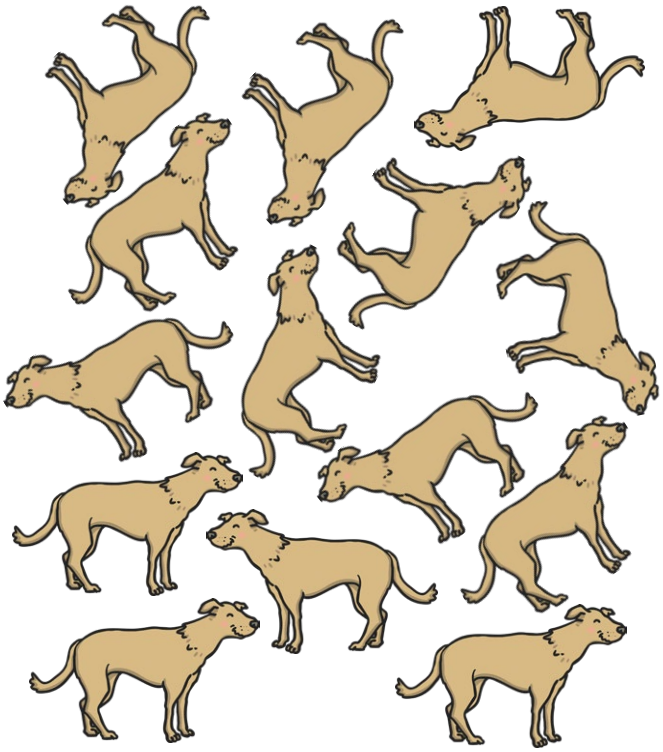

Circle $\frac{1}{2}$ of the dogs.

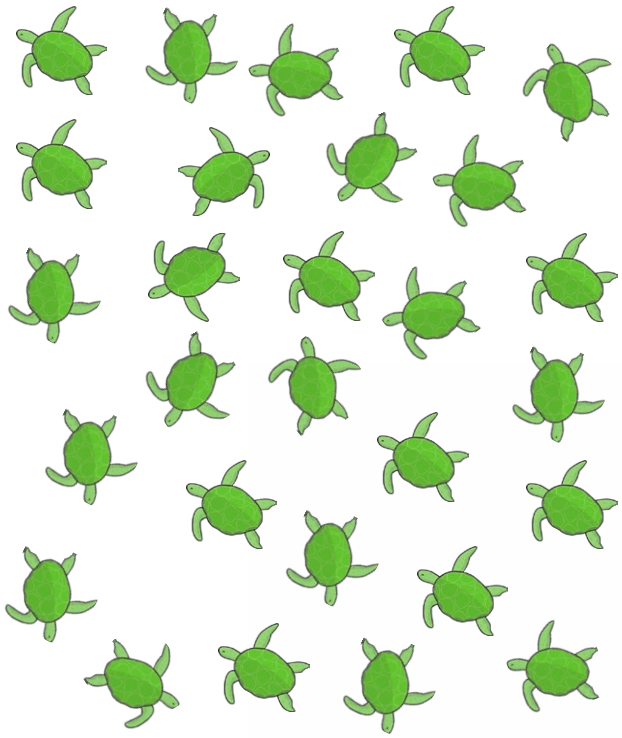

Circle $\frac{1}{4}$ of the turtles.

Finding Half and Quarter

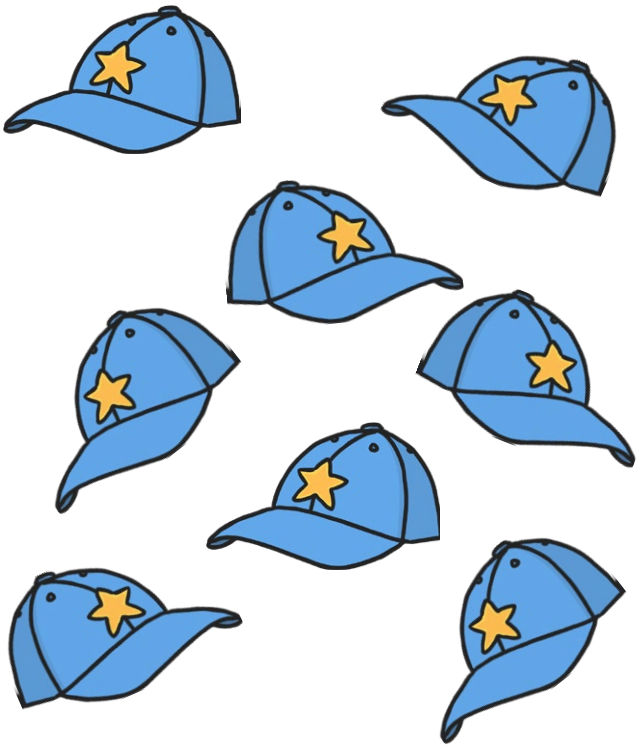

Circle $\frac{1}{4}$ of the caps.

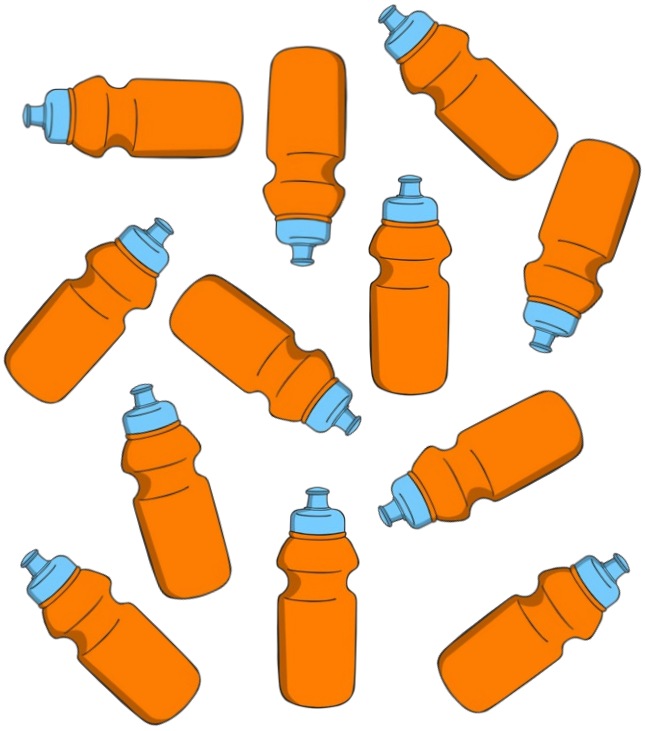

Circle $\frac{1}{2}$ of the bottles.

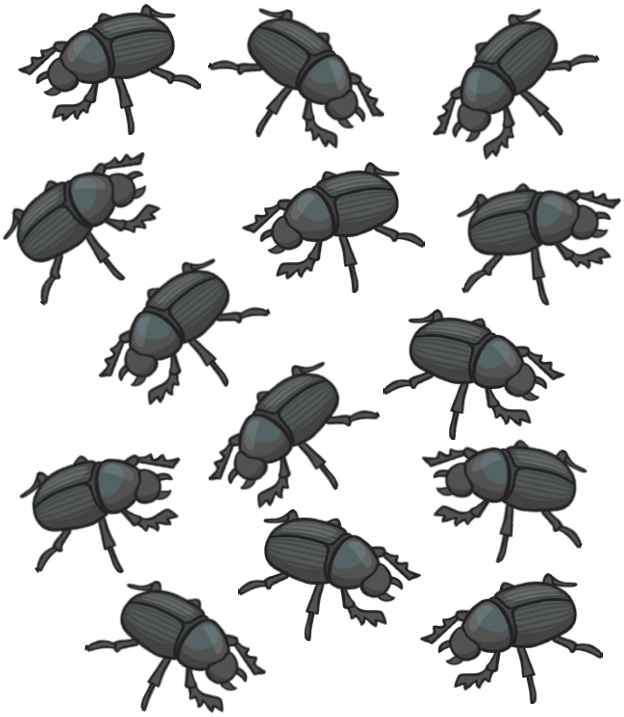

Circle $\frac{1}{2}$ of the beetles.

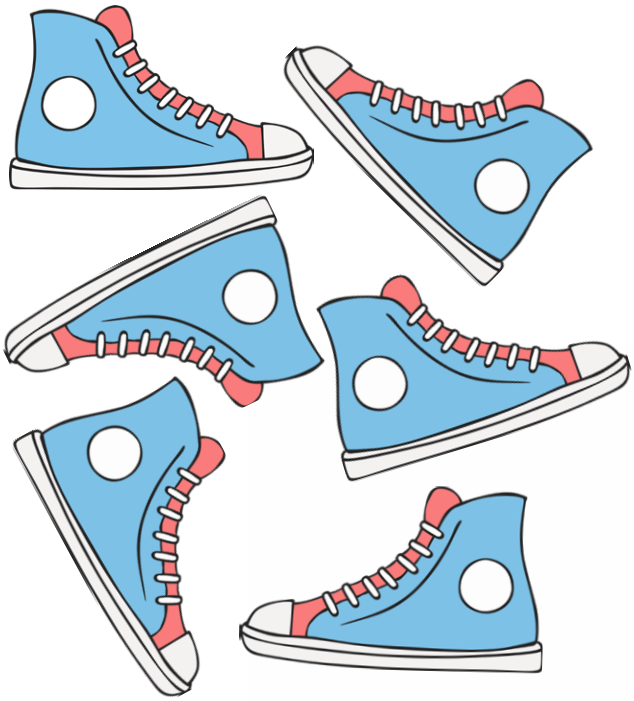

Circle $\frac{1}{2}$ of the shoes.

Finding Half and Quarter

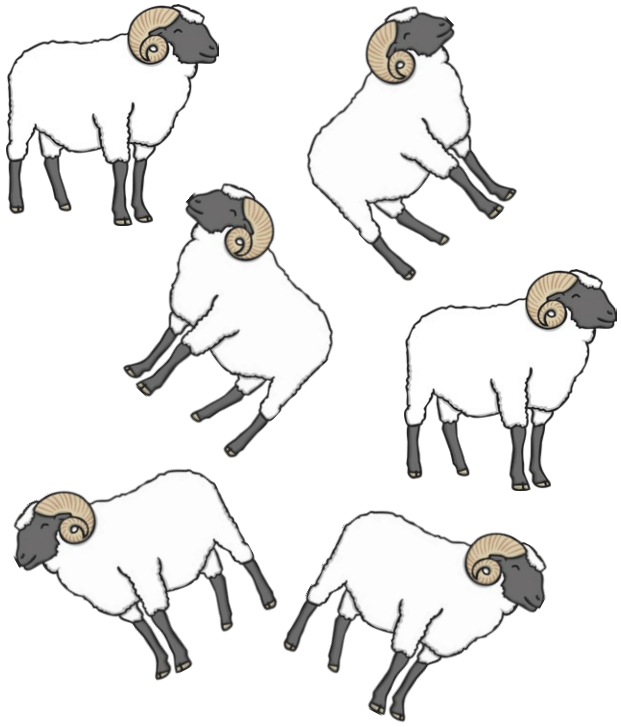

Circle $\frac{1}{2}$ of the sheep.

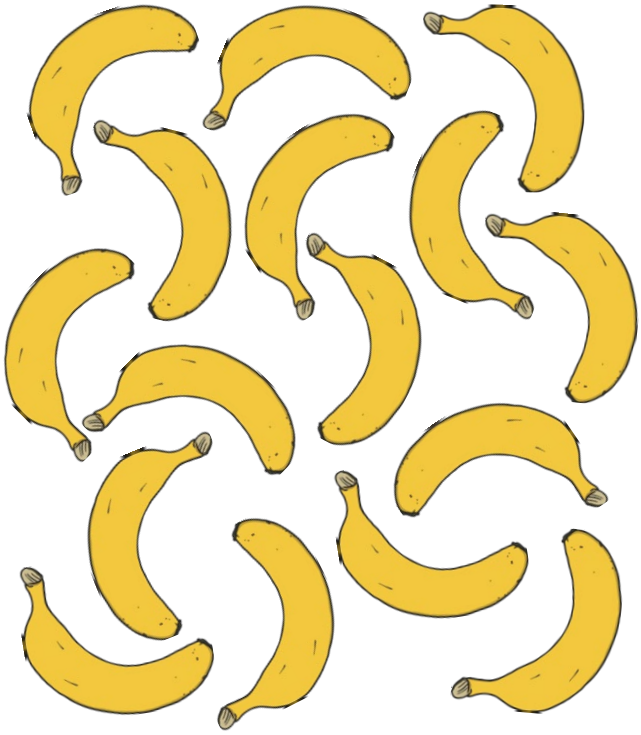

Circle $\frac{1}{4}$ of the bananas.

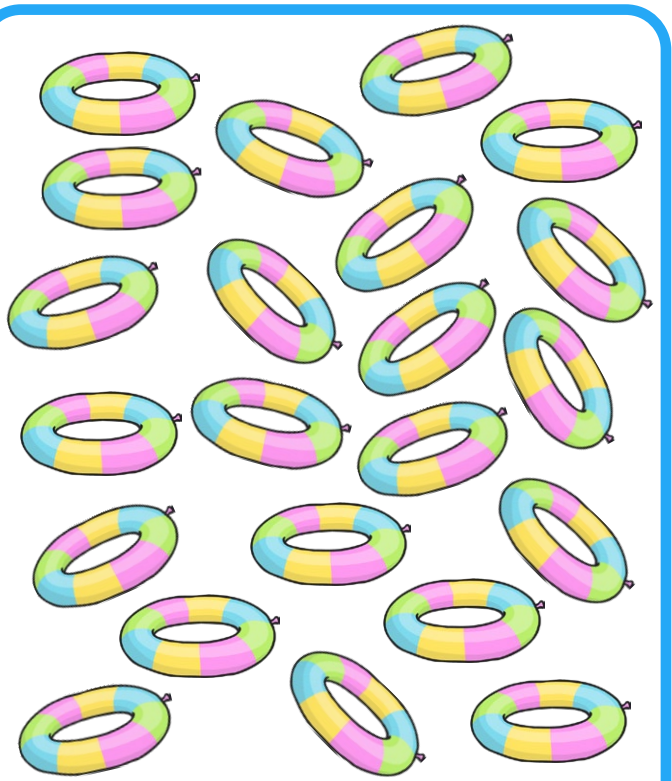

Circle $\frac{1}{2}$ of the rings.

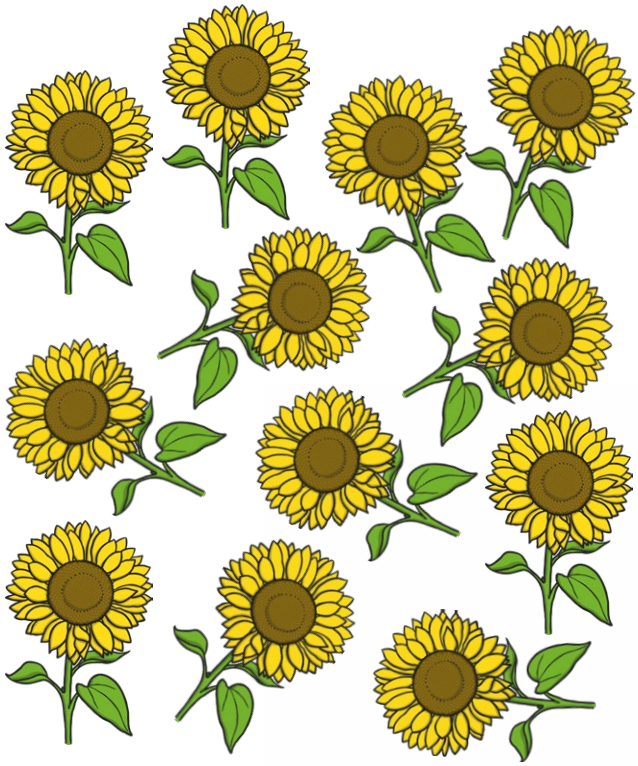

Circle $\frac{1}{4}$ of the flowers.